Whole Hours: Identify

1st grade: Telling Time

Write what time it is below the clock

1.)

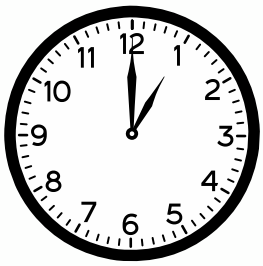

2.)

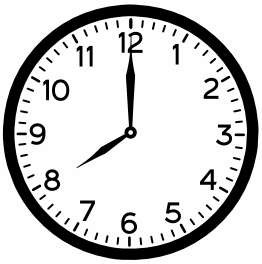

3.)

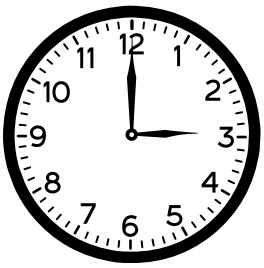

4.)

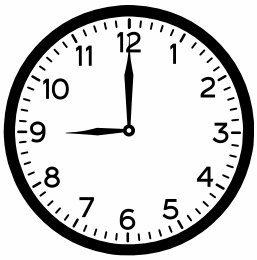

5.)

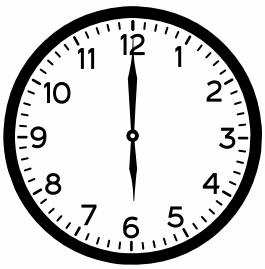

6.)

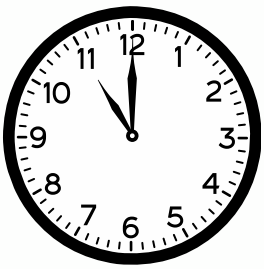

7.)

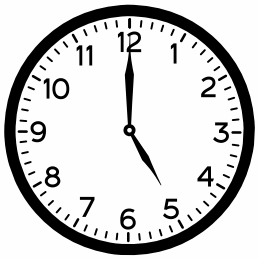

8.)

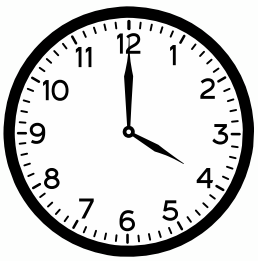

9.)

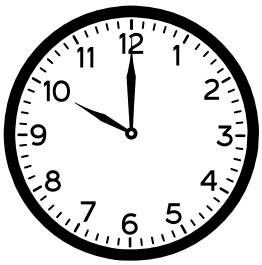