Subtracting Double Digits Vertical 1F

1st grade: Subtraction

Find the difference

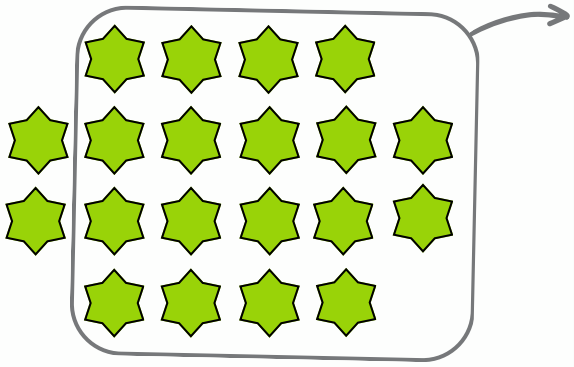

20 - 18 = _____

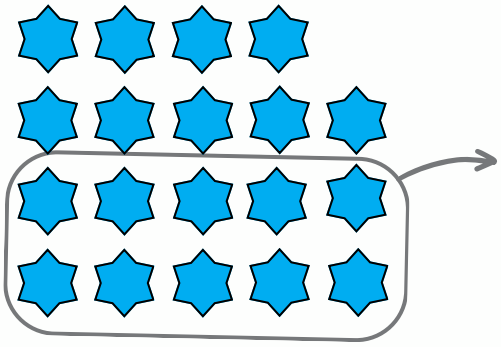

19 - 10 = _____

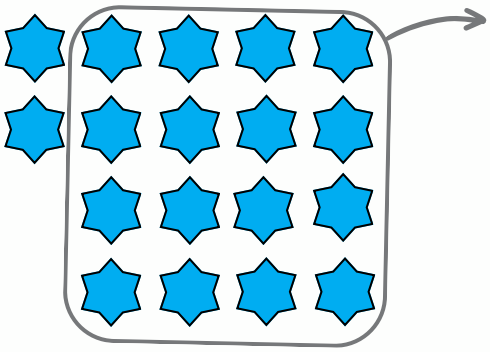

18 - 16 = _____

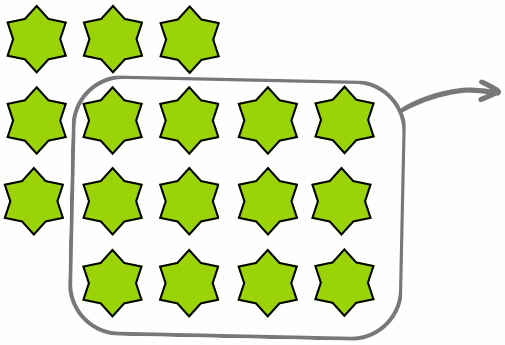

17 - 12 = _____