Subtracting Double Digits Vertical 1B

1st grade: Subtraction

Find the difference

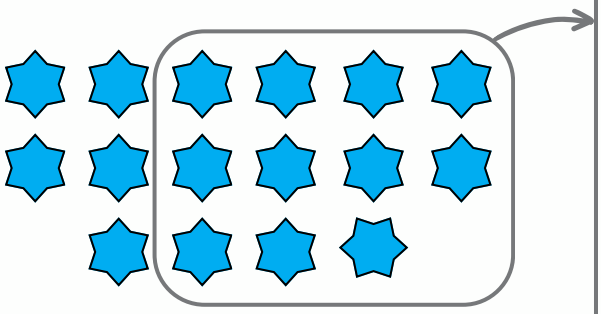

16 - 11 = _____

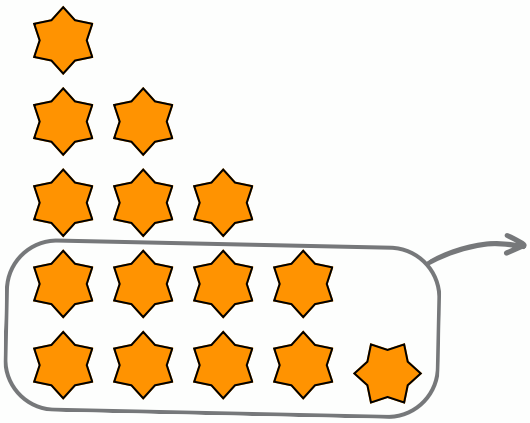

15 - 9 = _____

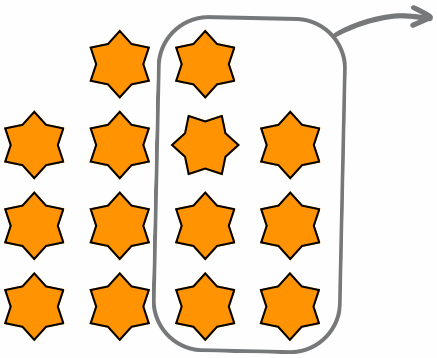

14 - 7 = _____

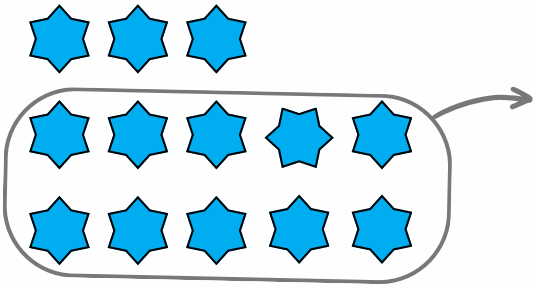

13 - 10 = _____